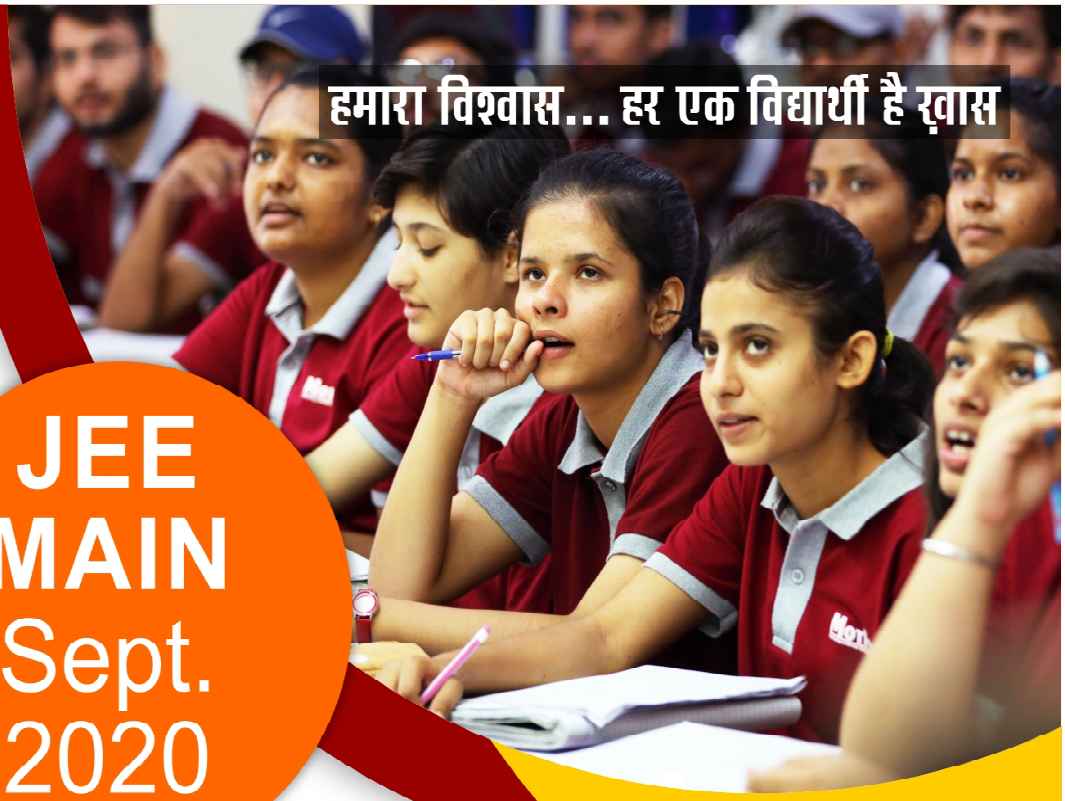

JEE MAIN Sept. 2020

QUESTION PAPER WITH SOLUTION

PHYSICS _ 6 Sep. _ SHIFT - 1

IIT NIT XI, XII & XII Pass | AIIMS NEET XI, XII & XII Pass | BOARDS NTSE OLYMPIADS V to X Class | RESIDENTIAL COACHING PROGRAM rona Discipline-Bridge between dreams & Success

MOTION™
H.O. : 394, Rajeev Gandhi Nagar, Kota
www.motion.ac.in | ✉: info@motion.ac.in

1.

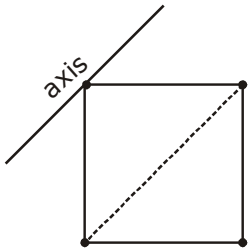

Four point masses, each of mass m, are fixed at the corners of a square of side l. The square is rotating with angular frequency ω, about an axis passing through one of the corners of the square and parallel to its diagonal, as shown in the figure. The angular momentum of the square about this axis is :

(1) $4\ ml^2\omega$ (2) $2\ ml^2\omega$ (3) $3\ ml^2\omega$ (4) $ml^2\omega$

Sol. **(3)**

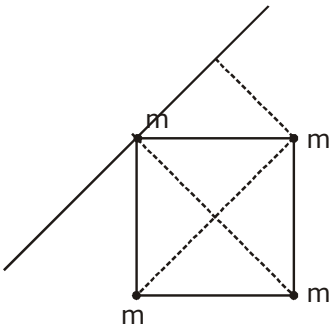

$L = I\omega$

$$I = m\left(\frac{a}{\sqrt{2}}\right)^2 x\,2 + m\left(\sqrt{2}a\right)^2$$

$= ma^2 + 2ma^2$

$\therefore L = I\omega = 3ml^2\omega$ $(a = l)$

2. A screw gauge has 50 divisions on its circular scale. The circular scale is 4 units ahead of the pitch scale marking, prior to use. Upon one complete rotation of the circular scale, a displacement of 0.5mm is noticed on the pitch scale. The nature of zero error involved and the least count of the screw gauge, are respectively :

(1) Positive, 0.1 mm (2) Positive, 0.1 μm
(3) Positive, 10 μm (4) Negative, 2 μm

2. **(3)**

$$= L.C = \frac{0.5}{50}mm = 1\times10^{-5}m = 10\mu m$$

CRASH COURSE
FOR JEE ADVANCED 2020
FREE Online Lectures Available on YouTube
Go Premium at ₹ 1100
◆ Doubt Support ◆ Advanced Level Test Access
◆ Live Test Paper Discussion ◆ Final Revision Exercises
Start Date: 07 Sept. 2020

3. An electron, a doubly ionized helium ion (He^{++}) and a proton are having the same kinetic energy. The relation between their respective de-Broglie wavelengths λ_e, $\lambda_{He^{++}}$ and λ_p is :

(1) $\lambda_e > \lambda_p > \lambda_{He^{++}}$

(2) $\lambda_e > \lambda_{He^{++}} > \lambda_p$

(3) $\lambda_e < \lambda_p < \lambda_{He^{++}}$

(4) $\lambda_e < \lambda_{He^{++}} = \lambda_p$

Sol. **(1)**

$$\lambda = \frac{h}{p} = \frac{h}{\sqrt{2mK \cdot E}}$$

$$\gamma = \frac{C_p}{C_d} = 1 + \frac{2}{f} = 1 + \frac{2}{5} = \frac{7}{5}$$

$m_{He} > m_p > m_e$

$\lambda_{He} < \lambda_p < \lambda_e$

4.

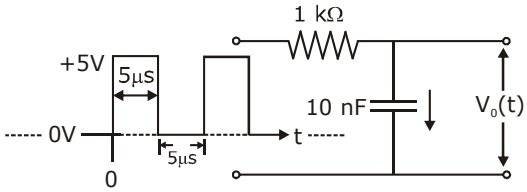

For the given input voltage waveform $V_{in}(t)$, the output voltage waveform $V_o(t)$, across the capacitor is correctly depicted by :

(1)
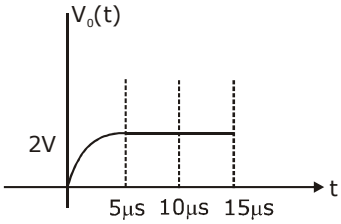

(2)
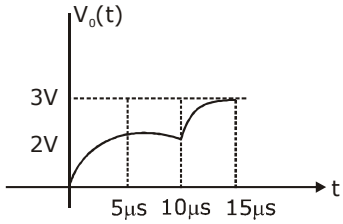

(3)
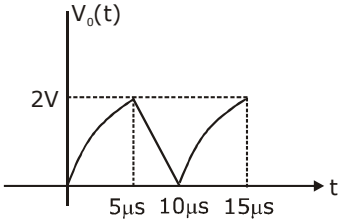

(4)
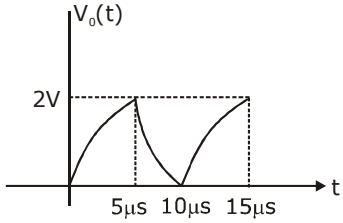

Sol. **(2)**

Answer is (2) because capacitor is charging then discharging then again charging.
But during discharging not possible to discharge 100%.

CRASH COURSE
FOR JEE ADVANCED 2020
FREE Online Lectures Available on YouTube
Go Premium at ₹ 1100
◆ Doubt Support ◆ Advanced Level Test Access
◆ Live Test Paper Discussion ◆ Final Revision Exercises
Start Date: 07 Sept. 2020

5.

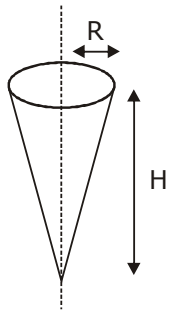

Shown in the figure is a hollow icecream cone (it is open at the top). If its mass is M, radius of its top, R and height, H, then its moment of inertia about its axis is :

(1) $\frac{MR^2}{2}$ (2) $\frac{MR^2}{3}$ (3) $\frac{M(R^2+H^2)}{4}$ (4) $\frac{MH^2}{3}$

Sol. **(1)**

$I = \frac{mR^2}{2}$

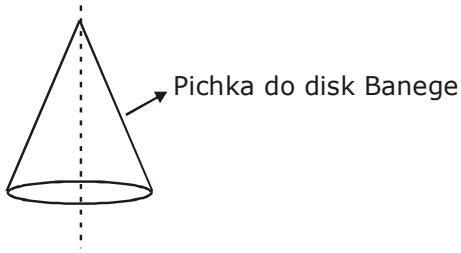

6. A satellite is in an elliptical orbit around a planet P. It is observed that the velocity of the satellite when it is farthest from the planet is 6 times less than that when it is closest to the planet. The ratio of distances between the satellite and the planet at closest and farthest points is:

(1) 1 : 2 (2) 1 : 3 (3) 1 : 6 (4) 3 : 4

Sol. **(3)**

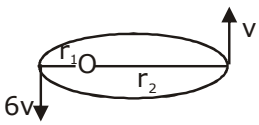

$L_i = L_f$

$m \cdot 6vr_1 = m \cdot vr_2$

$6r_1 = r_2$

$\Rightarrow \frac{r_1}{r_2} = \frac{1}{6}$

CRASH COURSE
FOR JEE ADVANCED 2020
FREE Online Lectures Available on YouTube
Go Premium at ₹ 1100
◆ Doubt Support ◆ Advanced Level Test Access
◆ Live Test Paper Discussion ◆ Final Revision Exercises
Start Date: 07 Sept. 2020

7. You are given that Mass of $^{7}_{3}Li = 7.0160\,u$,

Mass of $^{4}_{2}He = 4.0026\,u$

and Mass of $^{1}_{1}H = 1.0079\,u$.

When 20 g of $^{7}_{3}Li$ is converted into $^{4}_{2}He$ by proton capture, the energy liberated, (in kWh), is: [Mass of nucleon = 1 GeV/c^2]

(1) 6.82×10^5 (2) 4.5×10^5 (3) 8×10^6 (4) 1.33×10^6

Sol. **(4)**

$^{7}_{3}Li + {}_{1}e^{+} \rightarrow 2\,^{4}_{2}He$

$\Delta m \Rightarrow [m_{Li} + m_H] - 2\,[M_{He}]$

$\rightarrow \Delta m = (7.0160 + 1.0079) - 2 \times 4.0003$

$= 0.0187$

Energy released in 1 reaction $\Rightarrow \Delta mc^2$

In use of 7.016 u Li energy is Δmc^2

In use of 1gm Li energy is $\dfrac{\Delta mc^2}{m_{Li}}$

In use of 20gm energy is $\Rightarrow \dfrac{\Delta mc^2}{m_{Li}} \times 20gm$

$$\frac{0.0187 \times 931.5 \times 10^6 \times 1.6 \times 10^{-19} \times \frac{20}{7} \times 6.023 \times 10^{23}}{36 \times 10^5}$$

$= 1.33 \times 10^6$

8. If the potential energy between two molecules is given by $U = -\dfrac{A}{r^6} + \dfrac{B}{r^{12}}$, then at equilibrium, separation between molecules, and the potential energy are :

(1) $\left(\dfrac{2B}{A}\right)^{1/6}, -\dfrac{A^2}{4B}$ (2) $\left(\dfrac{2B}{A}\right)^{1/6}, -\dfrac{A^2}{2B}$ (3) $\left(\dfrac{B}{A}\right)^{1/6}, 0$ (4) $\left(\dfrac{B}{2A}\right)^{1/6}, -\dfrac{A^2}{2B}$

Sol. **(1)**

$F = \dfrac{-dU}{dr} = \dfrac{-d}{dr}(-Ar^{-6} + Br^{-12})$ for equation F = 0

$= \dfrac{A(-6)}{r^7} + \dfrac{B \cdot 12}{r^{13}} = 0$

$\dfrac{12B}{r^{13}} = \dfrac{6A}{r^7}$

$r = \left(\dfrac{2B}{A}\right)^{1/6}$

CRASH COURSE
FOR JEE ADVANCED 2020
FREE Online Lectures Available on YouTube
Go Premium at ₹ 1100
◆ Doubt Support ◆ Advanced Level Test Access
◆ Live Test Paper Discussion ◆ Final Revision Exercises
Start Date: 07 Sept. 2020

$$U = \frac{-A}{\frac{2B}{A}} + \frac{B}{\left(\frac{2B}{A}\right)^2}$$

$$= \frac{-A^2}{2B} + \frac{A^2}{4B} = \frac{-A^2}{4B}$$

$\therefore$ Answer (1)

9. A clock has a continuously moving second's hand of 0.1 m length. The average acceleration of the tip of the hand (in units of ms^{-2}) is of the order of:

(1) 10^{-3} (2) 10^{-1} (3) 10^{-2} (4) 10^{-4}

Sol. **(1)**

$$a = \frac{v^2}{R} \qquad v = \frac{2\pi R}{60}$$

$$= \frac{4\pi^2 \cdot R^2}{(60)^2 R} = \frac{4\pi^2 R}{(60)^2} = \frac{4}{(60)^2} \times 10 \times 0.1 \approx 10^{-3}$$

10.

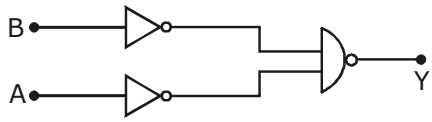

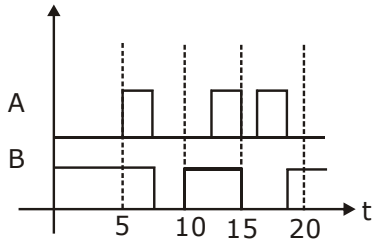

Identify the correct output signal Y in the given combination of gates (as shown) for the given inputs A and B.

(1)
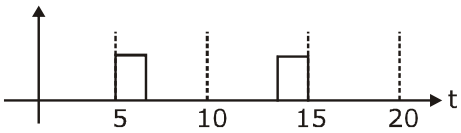

(2)
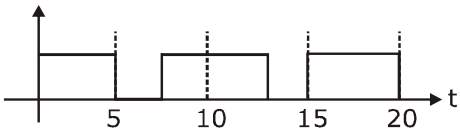

(3)
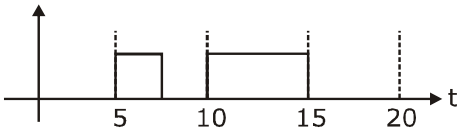

(4)
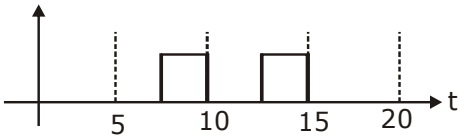

CRASH COURSE
FOR JEE ADVANCED 2020
FREE Online Lectures Available on YouTube
Go Premium at ₹ 1100
◆ Doubt Support ◆ Advanced Level Test Access
◆ Live Test Paper Discussion ◆ Final Revision Exercises
Start Date: 07 Sept. 2020

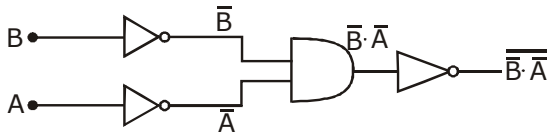

Sol. **None of the option is correct**

$\overline{\overline{A}\cdot\overline{B}} = \overline{\overline{A}} + \overline{\overline{B}} = A + B$

11. An electron is moving along +x direction with a velocity of 6×10^6 ms^{-1}. It enters a region of uniform electric field of 300 V/cm pointing along +y direction. The magnitude and direction of the magnetic field set up in this region such that the electron keeps moving along the x direction will be:

(1) 3×10^{-4} T, along –z direction
(2) 5×10^{-3} T, along –z direction
(3) 5×10^{-3} T, along +z direction
(4) 3×10^{-4} T, along +z direction

Sol. **(3)**

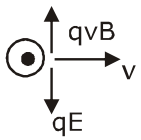

$\vec{B}$ must be in +z axis.

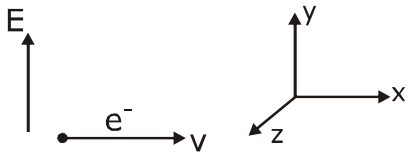

$qE = qVB$

$E = 300\dfrac{v}{10^{-2}m}$

$= 30000$ v/m

$B = \dfrac{E}{V} = \dfrac{3\times10^4}{6\times10^6} = 5\times10^{-3}T$

12.

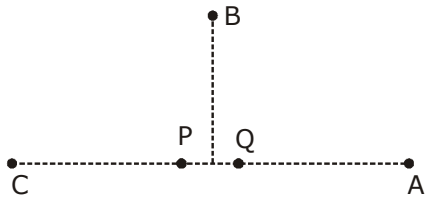

In the figure below, P and Q are two equally intense coherent sources emitting radiation of wavelength 20 m. The separation between P and Q is 5 m and the phase of P is ahead of that of Q by 90°. A, B and C are three distinct points of observation, each equidistant from the midpoint of PQ. The intensities of radiation at A, B, C will be in the ratio:

(1) 4 : 1 : 0
(2) 2 : 1 : 0
(3) 0 : 1 : 2
(4) 0 : 1 : 4

CRASH COURSE
FOR JEE ADVANCED 2020
FREE Online Lectures Available on YouTube
Go Premium at ₹ 1100
◆ Doubt Support ◆ Advanced Level Test Access
◆ Live Test Paper Discussion ◆ Final Revision Exercises
Start Date: 07 Sept. 2020

Sol. **(2)**

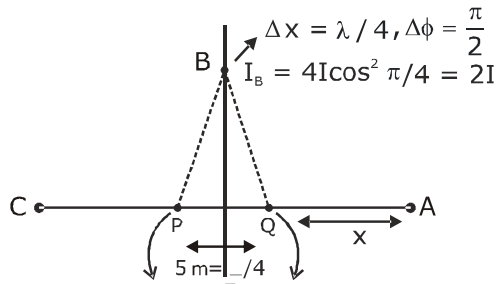

$A\sin(\omega t - k(x + \lambda/4) + \frac{\pi}{2})$ $A\sin(\omega t - kx)$

$A\sin(\omega t - kx - \frac{2\pi}{\lambda} \times \frac{\lambda}{4} + \frac{\pi}{2})$

$A\sin(\omega t - kx)$

$\Delta x = \lambda/2$ $\Delta\phi = \pi$ $I_C = O$

$\therefore$ at A $\Delta x_{effective} = 0$ or phase difference = 0
$\therefore I_A = 4I$
{Same logic as A point but opposits}
$\therefore$ Answer is 2.

13. A point like object is placed at a distance of 1 m in front of a convex lens of focal length 0.5 m. A plane mirror is placed at a distance of 2 m behind the lens. The position and nature of the final image formed by the system is:

(1) 1 m from the mirror, virtual
(2) 2.6 m from the mirror, virtual
(3) 1 m from the mirror, real
(4) 2.6 m from the mirror, real

Sol. **(1, 2 Both are correct)**

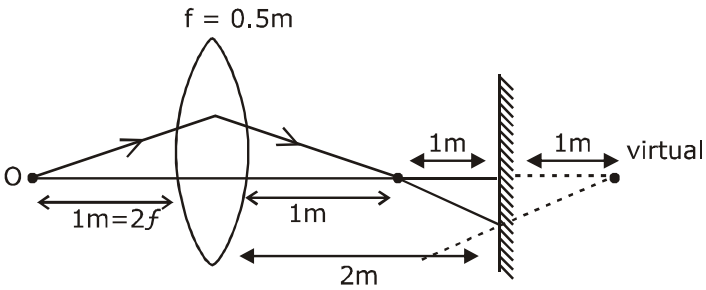

for IIIrd Refraction, u = –3

$\frac{1}{V} + \frac{1}{3} = \frac{2}{1}$

CRASH COURSE
FOR JEE ADVANCED 2020
FREE Online Lectures Available on YouTube
Go Premium at ₹ 1100
◆ Doubt Support ◆ Advanced Level Test Access
◆ Live Test Paper Discussion ◆ Final Revision Exercises
Start Date: 07 Sept. 2020

$V = \frac{3}{5} = 0.6$

from mirror = 2.6m

14. An insect is at the bottom of a hemispherical ditch of radius 1 m. It crawls up the ditch but starts slipping after it is at height h from the bottom. If the coefficient of friction between the ground and the insect is 0.75, then h is: ($g = 10\ ms^{-2}$)

(1) 0.45 m (2) 0.60 m (3) 0.20 m (4) 0.80 m

Sol. **(3)**

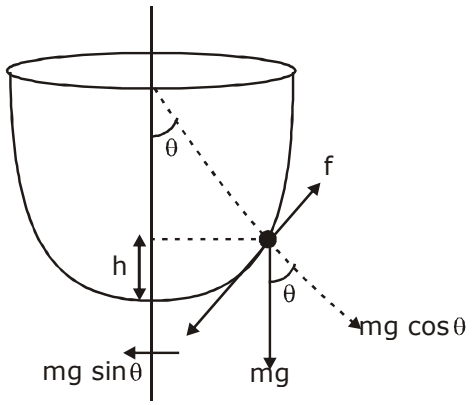

$f = mg \sin\theta$

$f = \mu mg \cos\theta$

$\mu mg\cos\theta = mg\sin\theta$

$\tan\theta = \mu$

$\tan\theta = \frac{3}{4}$

$\cos\theta = \frac{4}{\sqrt{16+9}} = \frac{4}{5}$

$h = 1(1-\cos\theta) = 1 - \frac{4}{5} = \frac{1}{5}$

$h = \frac{1}{5} = 0.2m$

CRASH COURSE
FOR JEE ADVANCED 2020
FREE Online Lectures Available on YouTube
Go Premium at ₹ 1100
◆ Doubt Support ◆ Advanced Level Test Access
◆ Live Test Paper Discussion ◆ Final Revision Exercises
Start Date: 07 Sept. 2020

15. Molecules of an ideal gas are known to have three translational degrees of freedom and two rotational degrees of freedom.The gas is maintained at a temperature of T. The total internal energy, U of a mole of this gas, and the value of $\gamma\left(=\frac{C_p}{C_v}\right)$ are given, respectively by:

(1) $U = \frac{5}{2}RT$ and $\gamma = \frac{7}{5}$

(2) $U = 5RT$ and $\gamma = \frac{6}{5}$

(3) $U = 5RT$ and $\gamma = \frac{7}{5}$

(4) $U = \frac{5}{2}RT$ and $\gamma = \frac{6}{5}$

Sol. **(1)**

$$U = \frac{f}{2}nRT = \frac{5}{2}nRT\begin{pmatrix} C_p - C_v = R \\ C_v = \frac{f}{2}R \end{pmatrix}, \gamma = \frac{C_p}{C_d} \Rightarrow 1 + \frac{2}{f} = 1 + \frac{2}{5} = \frac{7}{5}$$

16. An object of mass m is suspended at the end of a massless wire of length L and area of cross-section A. Young modulus of the material of the wire is Y. If the mass is pulled down slightly its frequency of oscillation along the vertical direction is:

(1) $f = \frac{1}{2\pi}\sqrt{\frac{YA}{mL}}$

(2) $f = \frac{1}{2\pi}\sqrt{\frac{mL}{YA}}$

(3) $f = \frac{1}{2\pi}\sqrt{\frac{YL}{mA}}$

(4) $f = \frac{1}{2\pi}\sqrt{\frac{mA}{YL}}$

Sol. **(1)**

$$Y = \frac{F/A}{\Delta L/L}$$

$$Y = \frac{FL}{A\Delta L}$$

$$F = \frac{YA\Delta L}{L}$$

$$f = \frac{1}{2\pi}\sqrt{\frac{YA}{Lm}} \qquad \left(\frac{yA}{L} = k\right) \qquad \because T = 2\pi\sqrt{\frac{m}{k}}$$

17. An AC circuit has R= 100 Ω, C= 2 μF and L = 80 mH, connected in series. The quality factor of the circuit is:

(1) 20 (2) 2 (3) 0.5 (4) 400

CRASH COURSE
FOR JEE ADVANCED 2020
FREE Online Lectures Available on YouTube
Go Premium at ₹ 1100
◆ Doubt Support ◆ Advanced Level Test Access
◆ Live Test Paper Discussion ◆ Final Revision Exercises
Start Date: 07 Sept. 2020

Sol. **(2)**

$$Q = \frac{\omega L}{R}$$

$$\omega = \frac{1}{\sqrt{LC}}$$

$$= \frac{L}{R\sqrt{LC}} = \frac{1}{R}\sqrt{\frac{L}{C}}$$

$$= \frac{1}{100}\sqrt{\frac{80 \times 10^{-3}}{2 \times 10^{-6}}} = 2$$

18.

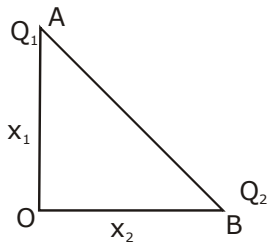

Charges Q_1 and Q_2 are at points A and B of a right angle triangle OAB (see figure). The resultant electric field at point O is perpendicular to the hypotenuse, then Q_1/Q_2 is proportional to:

(1) $\frac{x_2}{x_1}$ (2) $\frac{x_2^2}{x_1^2}$ (3) $\frac{x_1^3}{x_2^3}$ (4) $\frac{x_1}{x_2}$

Sol. **(4)**

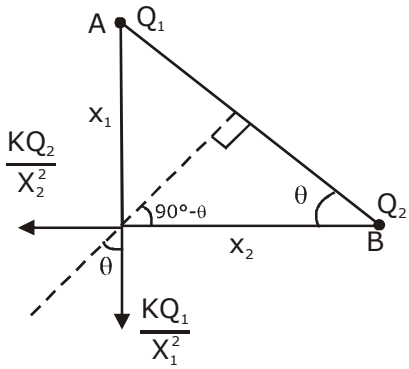

$$\tan\theta = \frac{kQ_2 / x_2^2}{kQ_1 / x_1^2} = \frac{x_1}{x_2}$$

CRASH COURSE
FOR JEE ADVANCED 2020
FREE Online Lectures Available on YouTube
Go Premium at ₹ 1100
◆ Doubt Support ◆ Advanced Level Test Access
◆ Live Test Paper Discussion ◆ Final Revision Exercises
Start Date: 07 Sept. 2020

$$\frac{Q_2 \cdot x_1^2}{Q_1 \cdot x_2^2} = \frac{X_1}{X_2}$$

$$\frac{Q_1}{Q_2} = \frac{x_1}{x_2}$$

19. A sound source S is moving along a straight track with speed v, and is emitting, sound of frequency v_O (see figure). An observer is standing at a finite distance, at the point O, from the track. The time variation of frequency heard by the observer is best represented by: (t_0 represents the instant when the distance between the source and observer is minimum)

(1)
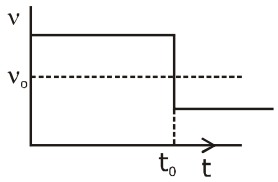

(2)
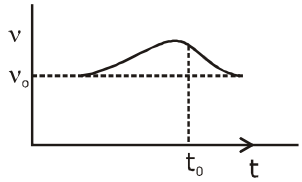

(3)
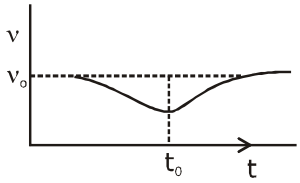

(4)
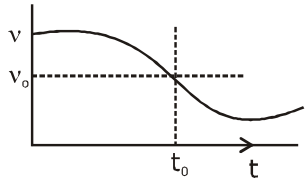

Sol. **(4)**

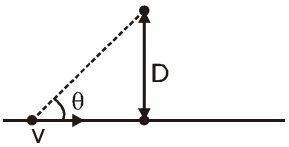

$$f_{observed} \Rightarrow \left(\frac{V_{sound}}{V_{sound} - v\cos\theta}\right) f_0$$

initially θ will be less ⇒ cosθ more

∴ $f_{observed}$ more, then it will decrease.

∴ Ans. 4

20. A particle of charge q and mass m is moving with a velocity $-v\hat{i}$ ($v \neq 0$) towards a large screen placed in the Y-Z plane at a distance d. If there is a magnetic field $\vec{B} = B_0\hat{k}$, the minimum value of v for which the particle will not hit the screen is:

CRASH COURSE
FOR JEE ADVANCED 2020
FREE Online Lectures Available on YouTube
Go Premium at ₹ 1100
◆ Doubt Support ◆ Advanced Level Test Access
◆ Live Test Paper Discussion ◆ Final Revision Exercises
Start Date: 07 Sept. 2020

(1) $\frac{qdB_0}{m}$ (2) $\frac{qdB_0}{3m}$ (3) $\frac{2qdB_0}{m}$ (4) $\frac{qdB_0}{2m}$

Sol. **(1)**

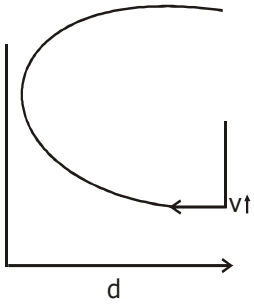

$d > R$

$d > \frac{mv}{qB_0}$

$v < \frac{qB_0 d}{m}$

21. Two bodies of the same mass are moving with the same speed, but in different directions in a plane. They have a completely inelastic collision and move together thereafter with a final speed which is half of their initial speed. The angle between the initial velocities of the two bodies (in degree) is _____.

21. **120**

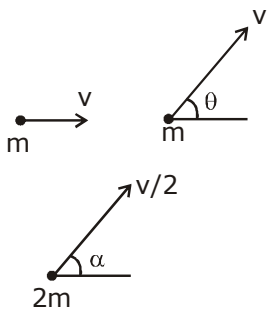

$\therefore$ In Horizontal Direction
By Momentum conservation.

$mv + mv\cos\theta = 2m\frac{v}{2}\cos\alpha$

$1 + \cos\theta = \cos\alpha$ ....(1)

CRASH COURSE
FOR JEE ADVANCED 2020
FREE Online Lectures Available on YouTube
Go Premium at ₹ 1100
◆ Doubt Support ◆ Advanced Level Test Access
◆ Live Test Paper Discussion ◆ Final Revision Exercises
Start Date: 07 Sept. 2020

In vertical direction
By Momentum conservation.

$$0 + mv\sin\theta = 2m\frac{v}{2}\sin\alpha$$

$$\sin\theta = \sin\alpha$$

$$1 + \cos\theta = \sqrt{1 - \sin^2\theta}$$

$$\theta = 120°$$

22. Suppose that intensity of a laser is $\left(\frac{315}{\pi}\right)$ W/m². The rms electric field, in units of V/m associated with this source is close to the nearest integer is _____.
($\epsilon_0 = 8.86 \times 10^{-12}$ C²Nm⁻²; c = 3×10^8 ms⁻¹)

Sol. **275**

$$I = \frac{1}{2}\varepsilon_0 C E_{rms}^2$$

$$\frac{3.15}{\pi} = \frac{1}{2} \times 8.86 \times 10^{-12} \times 3 \times 10^8 \times E_{rms}^2$$

$$E_{rms} = 275$$

23. The density of a solid metal sphere is determined by measuring its mass and its diameter. The maximum error in the density of the sphere is $\left(\frac{x}{100}\right)\%$. If the relative errors in measuring the mass and the diameter are 6.0% and 1.5% respectively, the value of x is_____.

Sol. **1050**

$$\rho = \frac{m}{\frac{4}{3}\pi\left(\frac{d}{2}\right)^3}$$

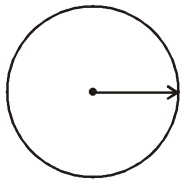

$$\rho = k \cdot \frac{m}{d^3}$$

$$\log\rho = \cancel{\log k}^{\,0} + \log m - 3\log d$$

diff.

$$\frac{d\rho}{\rho} = \frac{dm}{m} - 3 \cdot \frac{dd}{d}$$

= 6.0 + 3×1.5 = 10.5%
= x = 1050

CRASH COURSE
FOR JEE ADVANCED 2020
FREE Online Lectures Available on YouTube
Go Premium at ₹ 1100
◆ Doubt Support ◆ Advanced Level Test Access
◆ Live Test Paper Discussion ◆ Final Revision Exercises
Start Date: 07 Sept. 2020

24. Initially a gas of diatomic molecules is contained in a cylinder of volume V_1 at a pressure P_1 and temperature 250 K. Assuming that 25% of the molecules get dissociated causing a change in number of moles. The pressure of the resulting gas at temperature 2000 K, when contained in a volume $2V_1$ is given by P_2. The ratio P_2/P_1 is _____.

Sol. **5**

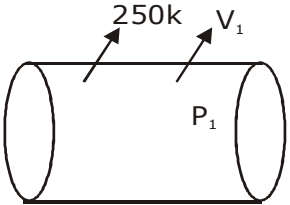

$pv = nRT$

$p_1v_1 = nR250$ (i)

25% will dissociate

out of 100

$\frac{3n}{4}$ molecules will remain same

S

$\frac{n}{4}$ mole become $\rightarrow \frac{n}{2}$

$\therefore$ Total molecules used

$\rightarrow \frac{3n}{4} + \frac{n}{2} = \frac{5n}{4}$

$P_2 2V_1 = \frac{5n}{4} \cdot R \cdot 2000 - (ii)$

Eq. (ii/i)

$\frac{2p_2v_1}{p_1v_1} = \frac{5nR \times 2000}{4nR \times 250}$

$\frac{P_2}{P_1} = 5$

25. A part of a complete circuit is shown in the figure. At some instant, the value of current I is 1A and it is decreasing at a rate of 10^2 A s^{-1}. The value of the potential difference $V_P - V_Q$, (in volts) at that instant, is _____.

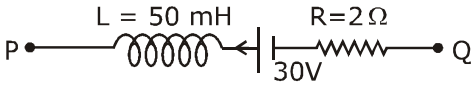

Sol. **33**

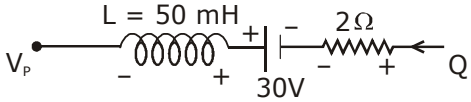

$V_P + L \cdot \frac{di}{dt} - 30 + 2i = V_Q$

$V_P + 50 \times 10^{-3}(-10^2) - 30 + 2 \times 1 = v_Q$

$V_P - V_Q = 35 - 2 = 33$

CRASH COURSE
FOR JEE ADVANCED 2020
FREE Online Lectures Available on YouTube
Go Premium at ₹ 1100
◆ Doubt Support ◆ Advanced Level Test Access
◆ Live Test Paper Discussion ◆ Final Revision Exercises
Start Date: 07 Sept. 2020

Admission
OPEN

जब इन्होने पूरा किया अपना सपना
तो आप भी पा सकते है लक्ष्य अपना

JEE MAIN RESULT 2019

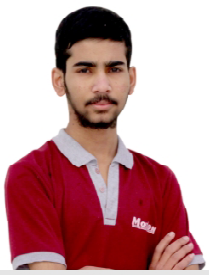

Nitin Gupta

Marks 335	Marks 149
13th (2019)	12th (2018)

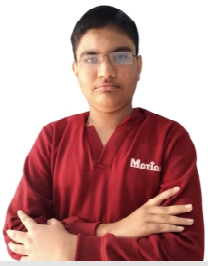

Shiv Modi

Marks 318	Marks 153
13th (2019)	12th (2018)

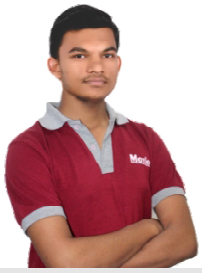

Ritik Bansal

Marks 308	Marks 218
13th (2019)	12th (2018)

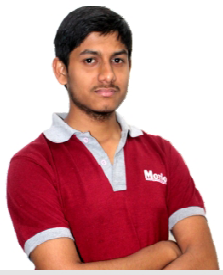

Shubham Kumar

Marks 300	Marks 153
13th (2019)	12th (2018)

KOTA'S PIONEER IN DIGITAL EDUCATION

1,95,00,000+ viewers | **72,67,900+** viewing hours | **2,11,000+** Subscribers

SERVICES	SILVER	GOLD	PLATINUM
Classroom Lectures (VOD)			
Live interaction	NA		
Doubt Support	NA		
Academic & Technical Support	NA		
Complete access to all content	NA		
Classroom Study Material	NA		
Exercise Sheets	NA		
Recorded Video Solutions	NA		
Online Test Series	NA		
Revision Material	NA		
Upgrade to Regular Classroom program	**Chargeable**	**Chargeable**	**Free**
Physical Classroom	NA	NA	
Computer Based Test	NA	NA	
Student Performance Report	NA	NA	
Workshop & Camp	NA	NA	
Motion Solution Lab- Supervised learning and instant doubt clearance	NA	NA	
Personalised guidance and mentoring	NA	NA	

FEE STRUCTURE

CLASS	SILVER	GOLD	PLATINUM
7th/8th	FREE	₹ 12,000	₹ 35,000
9th/10th	FREE	₹ 15,000	₹ 40,000
11th	FREE	₹ 29,999	₹ 49,999
12th	FREE	₹ 39,999	₹ 54,999
12th Pass	FREE	₹ 39,999	₹ 59,999

+ Student Kit will be provided at extra cost to Platinum Student.

* **SILVER (Trial)** Only valid 7 DAYS or First 10 Hour's Lectures.

** **GOLD (Online)** can be converted to regular classroom (Any MOTION Center) by paying difference amount after lockdown.

*** **PLATINUM (Online + Regular)** can be converted to regular classroom (Any MOTION Center) without any cost after lockdown.

New Batch Starting from :
16 & 23 September 2020

Zero Cost EMI Available

MOTION™

H.O. : 394, Rajeev Gandhi Nagar, Kota
www.motion.ac.in | ✉ : info@motion.ac.in